Watershed Hydrology

Unit Hydrograph

Unit hydrograph

- A unit hydrograph is defined as the hydrograph of direct runoff (DR) resulting from one unit depth (1 cm) of rainfall excess occurring uniformly over the basin and at a uniform rate for a specified duration (D hours).
- This method was first suggested by Sherman in 1932.
- Unit hydrograph relates direct runoff to the rainfall excess
- **Application**
  - Design of hydraulic structures
  - Extension of flood-flow records
  - Flood forecasting & warning system

Assumption of Unit Hydrograph

- **Time invariability of rainfall:** DRH for a given ER in a catchment is always same irrespective of when it occurs
- **Spatial invariability of rainfall:** Effective rainfall should be uniformly distributed over the whole catchment.

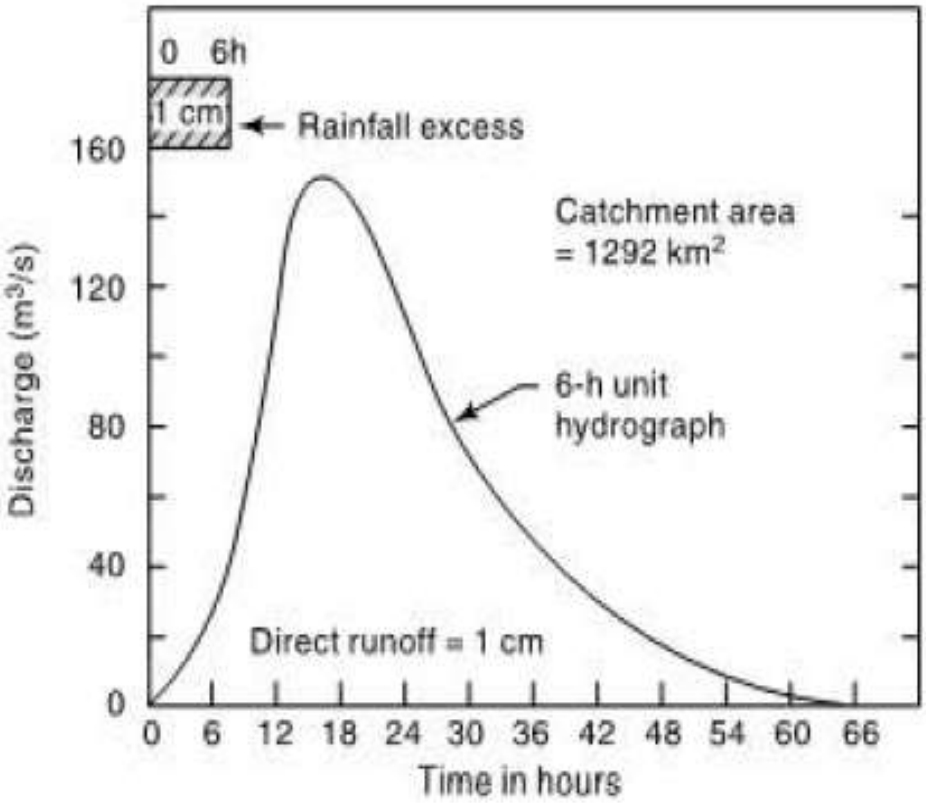

Typical 6-h Unit Hydrograph

- **Time base of the DRH (i.e., the duration of DRH):** Depends only on the effective rainfall duration (D), and is independent of the magnitude of the effective rainfall intensity.

- **Proportionality Principle:** DRH ordinates are proportional to the magnitude of effective rainfall intensity.

- **Time invariance principle:** Unit hydrograph (UH) reflects the basic effects of various physical characteristics of the basin, which do not change in time.

- **Linear response:** Linear response means if an input $x_1(t)$ causes an output $y_1(t)$ and an input $x_2(t)$ causes an output $y_2(t)$, then an input $x_1(t) + x_2(t)$ causes an output $y_1(t) + y_2(t)$.

- **Area limitation:** The linear UH theory can be applied only for a basin having drainage area between 200 ha - 5,00,000 ha(5000 km^2).

Principle of Superposition (for complex storms)

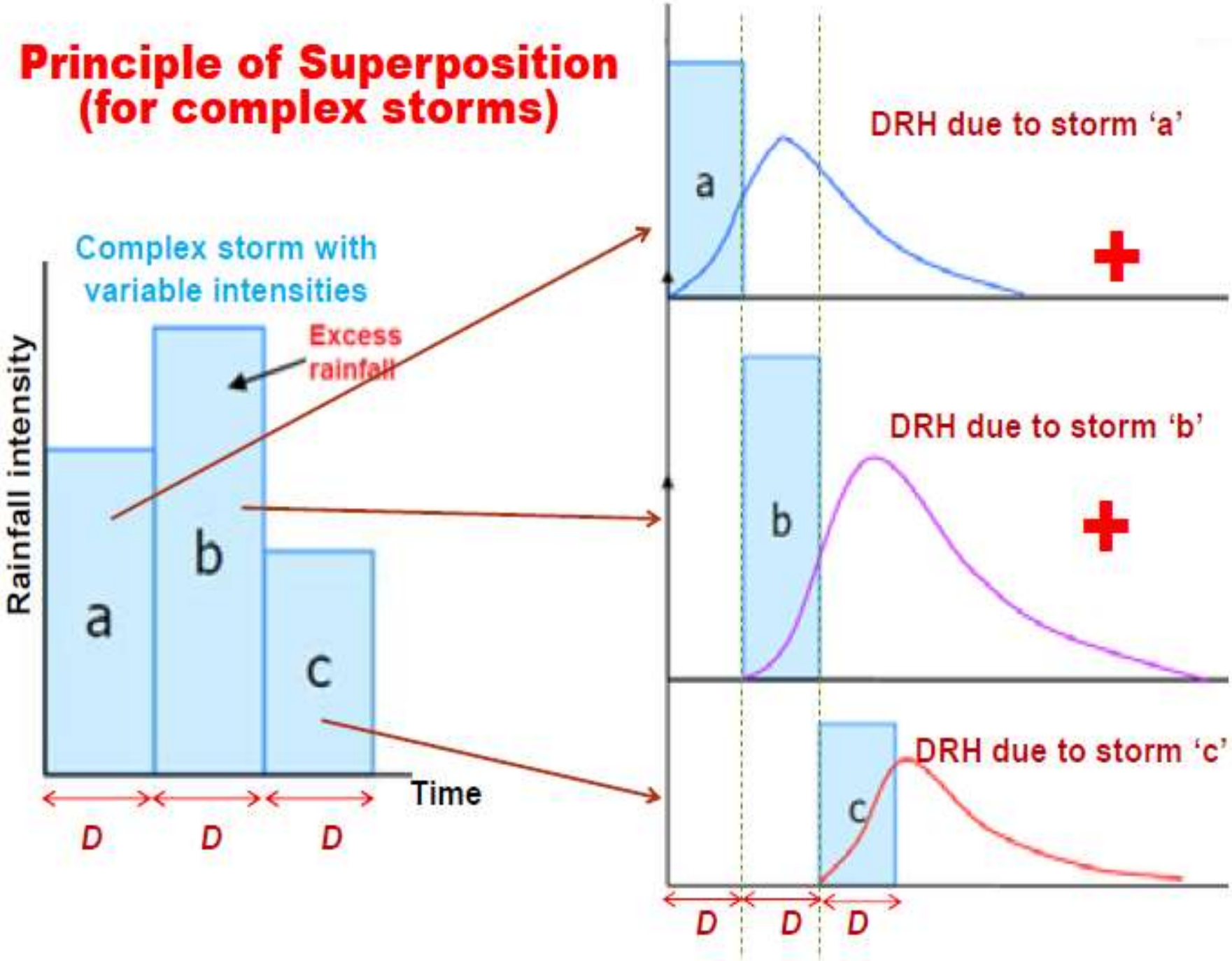

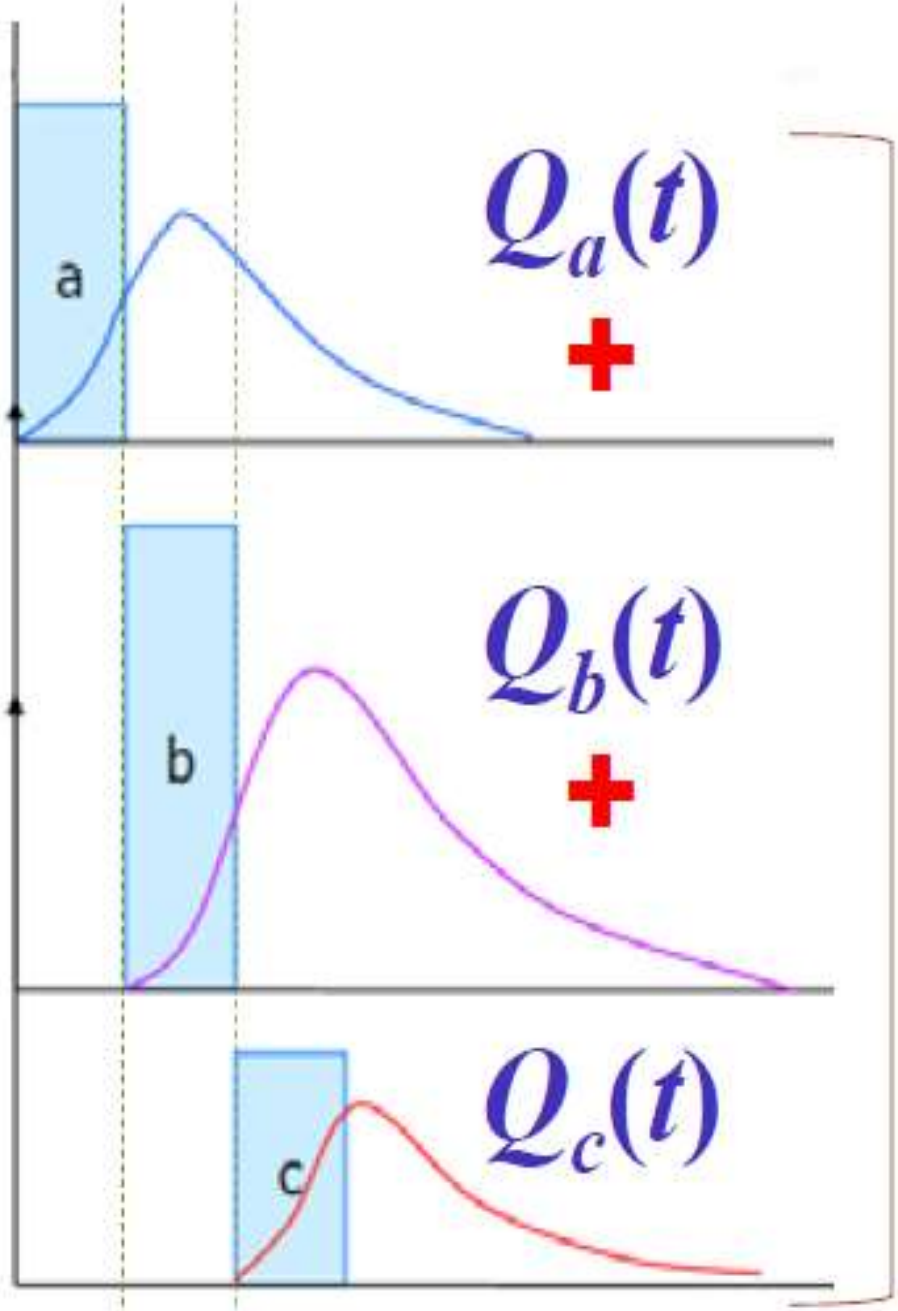

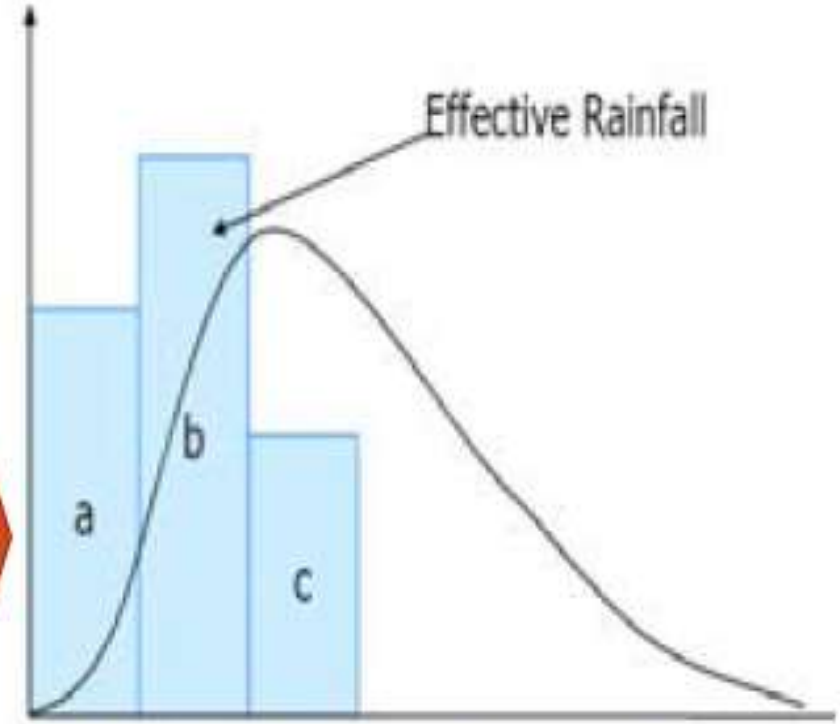

$$Q(t) = Q_a(t) + Q_b(t) + Q_c(t)$$

Direct Runoff= DR due to storm 'a' + DR due to storm 'b' + DR due to storm 'c'

Problem

Given below are the ordinates of a 6-h unit hydrograph for a catchment. Calculate the ordinates of the DRH due to a rainfall excess of 3.5 cm occurring in 6h.

Time (h)	UH ordinate (m^3/s)
0	0
6	25
12	50
18	85
24	100
30	150
36	120
42	95
48	75
54	40
60	20
66	15
72	0

Solution

Time (h)	UH ordinate (m^3/s)	Ordinate of 3.5 cm DRH (m^3/s)
0	0	0
6	25	87.5
12	50	175
18	85	297.5
24	100	350
30	150	525
36	120	420
42	95	332.5
48	75	262.5
54	40	140
60	20	70
66	15	52.5
72	0	0

Problem 2

Two storm each of 6-h duration and having rainfall excess values of 3.0 and 2.0 cm respectively occur successively. The 2cm ER rain follows the 3 cm rain. The 6h unit hydrograph for the catchment is the given in table. Calculate the resulting DRH.

Time (h)	UH ordinate (m^3/s)
0	0
3	25
6	50
9	85
12	125
15	160
18	185
21	160
24	110
27	60
30	36
33	25
36	16
39	8
42	0

Time (h)	UH ordinate (m^3/s)	Ordinate of 3cm DRH (col.2) x 3 (m^3/s)	Ordinate of 2cm DRH (col.2 lagged by 6h) x 2 (m^3/s)	Ordinate of 5cm DRH (col.3 +col.4) (m^3/s)
Col 1	Col 2	Col 3	Col 4	Col 5
0	0	0	-	0
3	25	75	-	75
6	50	150	0	150
9	85	255	50	305
12	125	375	100	475
15	160	480	170	650
18	185	555	250	805
21	160	480	320	800
24	110	330	370	700
27	60	180	320	500
30	36	108	220	328
33	25	75	120	195
36	16	48	72	120
39	8	24	50	74
42	0	0	32	32
45	0	0	16	16
48	0	0	0	0

Superposition Method

Problem 3

Given the ordinates of a 4-h unit hydrograph as below. Derive the ordinates of a 12 h unit hydrograph for the same catchment.

Time (h)	UH of 4 h ordinate (m^3/s)
0	0
4	20
8	80
12	130
16	150
20	130
24	90
28	52
32	27
36	15
40	5
44	0

Time (h)	ordinate of 4 h UH (m^3/s)			DRH of 3cm in 12 h (m^3/s) (col.3 +col.4+col.5)	Ordinate of 12-h UH (m^3/s) (col. 5 /3)
	A	B Lagged by 4-h	C Lagged by 8-h		
Col 1	Col 2	Col 3	Col 4	Col 5	Col 6
0	0	-	-	0	0
4	20	0	-	20	6.7
8	80	20	0	100	33.3
12	130	80	20	230	76.7
16	150	130	80	360	120.0
20	130	150	130	410	136.7
24	90	130	150	370	123.3
28	52	90	130	272	90.7
32	27	52	90	169	56.3
36	15	27	52	94	31.3
40	5	15	27	47	15.7
44	0	5	15	20	6.7
48		0	5	5	1.7
52			0	0	0

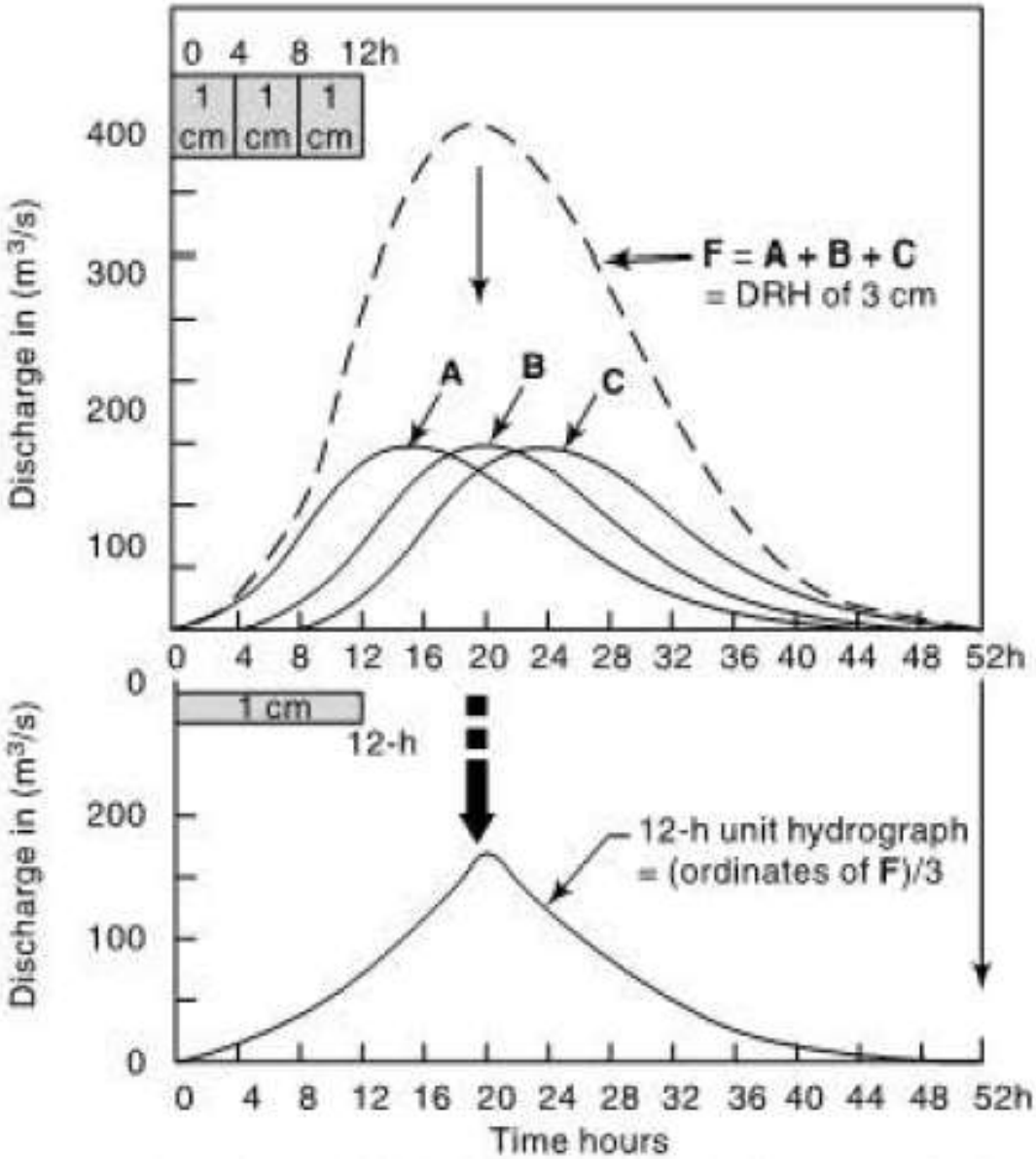

Construction of a 12-h Unit Hydrograph from a 4-h Unit Hydrograph–

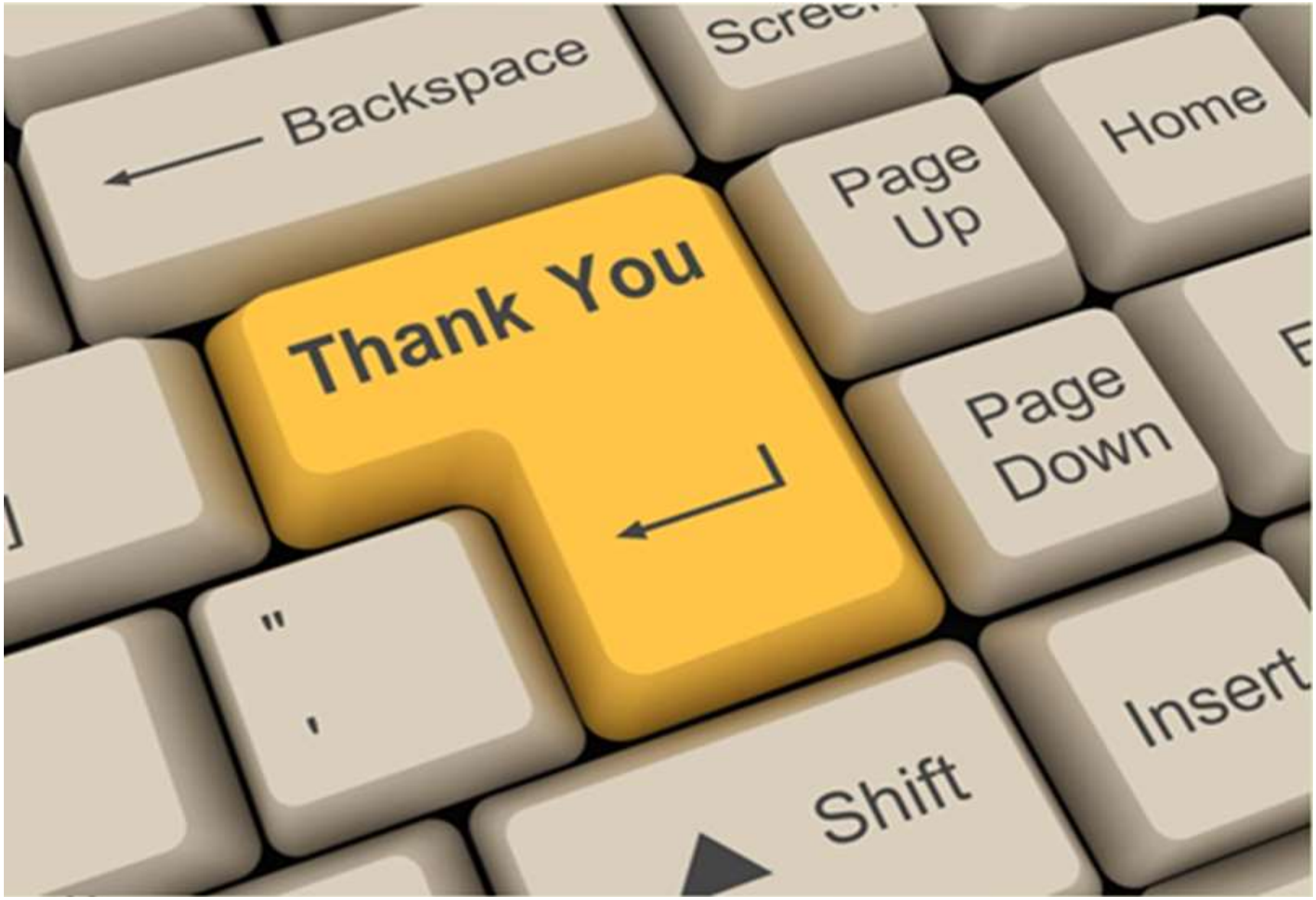
Backspace
Home
Page Up
Thank You
Page Down
Insert
Shift